A B C D E

9.

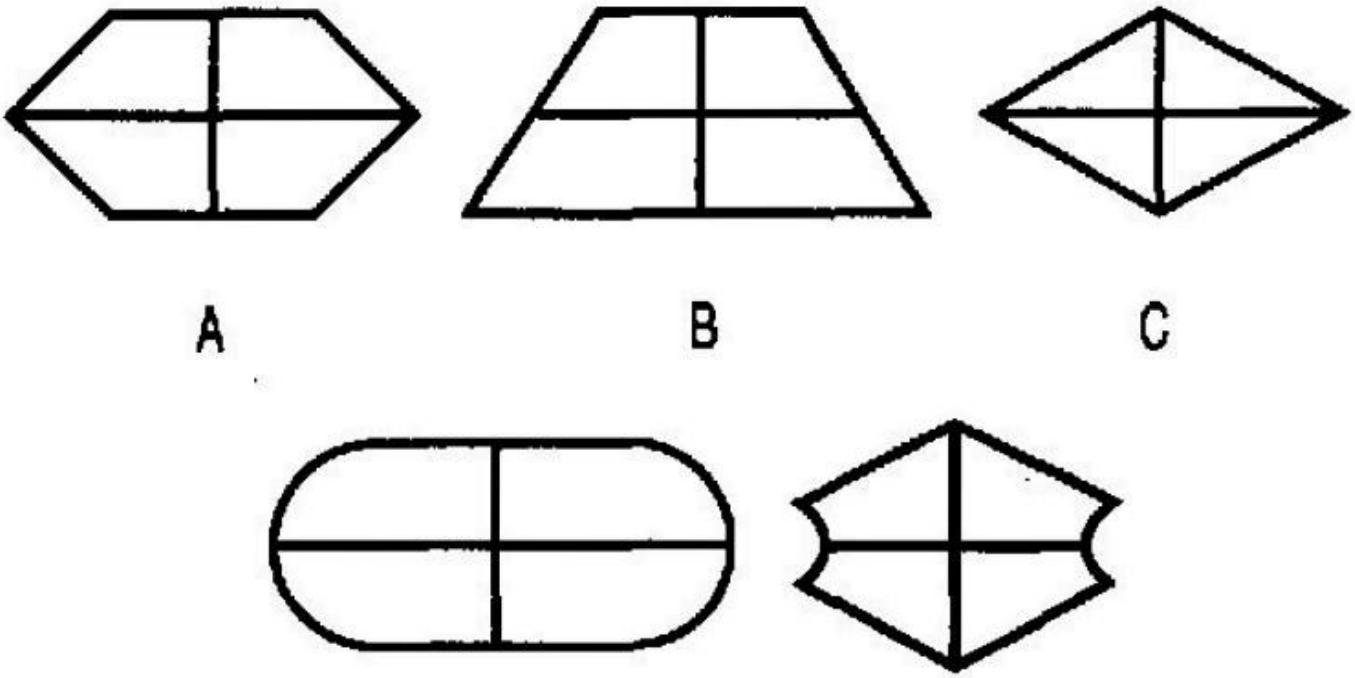

Which is the odd one out?

10.

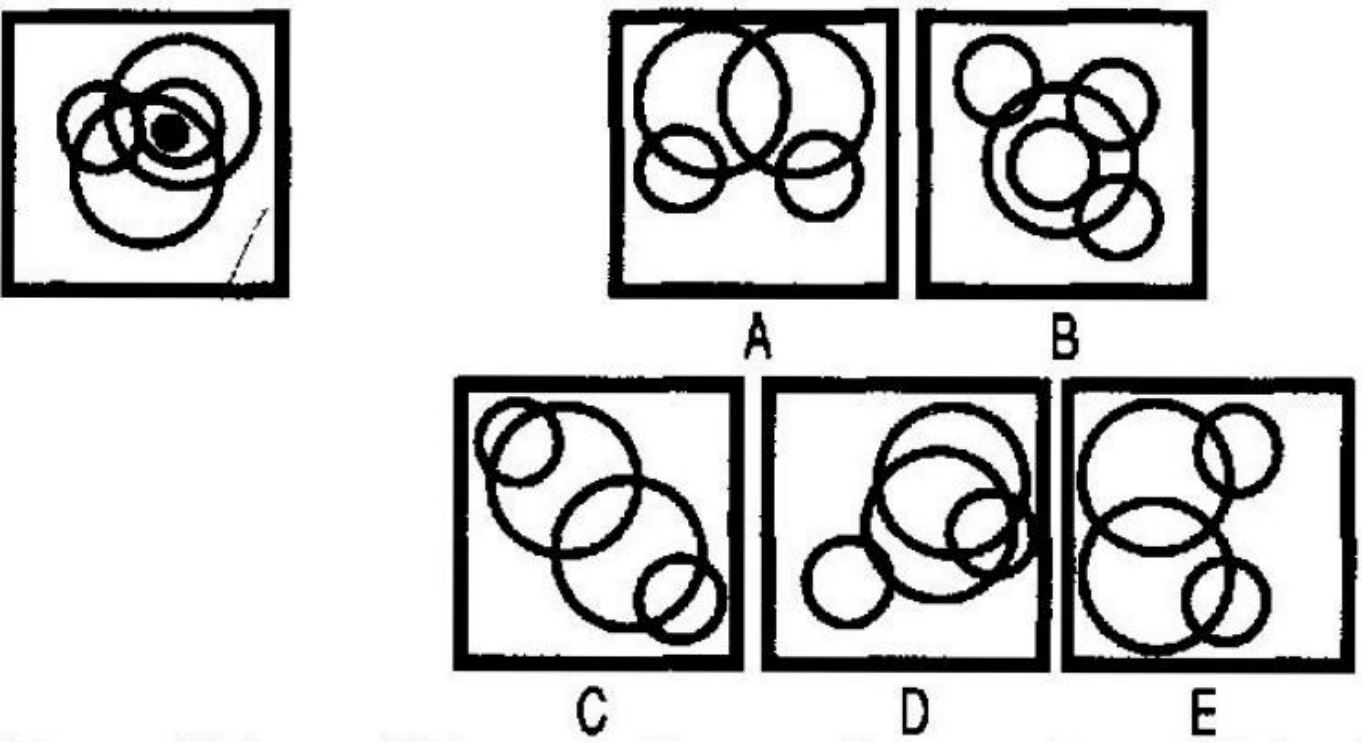

To which of the five boxes on the right can a dot be added so that it meets the same conditions as in the box on the left?